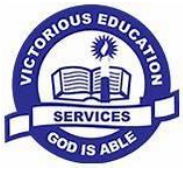

VES ONLINE

SEPTEMBER ASSESSMENT 2021

CLASS : PRIMARY SEVEN

SUBJECT : SOCIAL STUDIES AND RELIGIOUS EDUCATION

DURATION : 2 HOURS 15 MINUTES

Name: _____

Stream: _____ **Campus:** _____

DO NOT OPEN THIS BOOKLET UNTIL YOU ARE TOLD TO DO SO.

Read the following instructions carefully:

1. The paper has two sections **A** and **B**
2. Answer **ALL** questions. All answers to both sections **A** and **B** must be written in the spaces provided.
3. All answers must be written using a **blue** or **black** ball-point pen or ink.
4. Unnecessary changes of work may lead to loss of marks
5. Any **handwriting** that cannot easily be read may lead to loss of marks.

Do **not** fill anything in the boxes shown: "**For examiners' Use Only**" and those inside the question paper.

FOR EXAMINER'S USE ONLY

Qn. No.	Marks	Examiners' No.
1 – 10		
11 – 20		
21 – 30		
31 – 40		
41 – 50		
51		
52		
53		
54		
55		
TOTAL		

SECTION A.

1. Name the imaginary line from where other lines of latitudes are determined.

_____

2. Identify any one feature found on the school sign post.

_____

3. Give one way missionaries promoted the education service in Uganda.

_____

4. State one way a school can live in peace and friendship with its neighbours.

_____

5. Give one way Ugandans reacted towards colonial rule in Uganda.

_____

6. State any one practice that can help to promote security in a community.

_____

7. How can a telephone be useful to a school going child?

_____

8. Name the region of Africa where we find Somalia.

_____

9. Why is the 9th October 1962 an important date in Uganda?

_____

10. Give one advantage of having a small family size.

_____

11. Mention one item of trade that was introduced by the Arabs in East Africa.

_____

12. It is 5:00 pm in Kampala. What time will it be at the place which is at Greenwich Meridian?

_____

13. Give one reason why the Portuguese constructed Fort Jesus.

_____

14. Name the direction from which the Bantu entered Uganda.

_____

15. State any one resource that we get from swamps.

_____

16. Mention any one current member of the East African Community that was not a founder member in 1967.

_____

17. Give a reason why the government is extending hydro-electricity to rural areas.

_____

18.

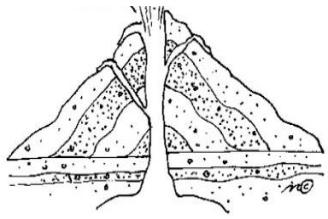

Name the process that led to the formation of the physical feature represented below.

_____

19. Why were most explorers who came to East Africa interested in finding the source of River Nile?

_____

20. What is the major source of government revenue in Uganda today?

_____

21. Apart from being born in Uganda, state any other way one can became a citizen of Uganda.

_____

22. Mention any one challenge the electoral commission faces during election.

_____

23. Mention any one aspect of climate which influences human settlement.

_____

24. Name the European country that granted Tanganyika independence in 1961.

_____

25. What makes Savana vegetation good for wildlife conservation?

_____

26. Give a reason why colonialists built roads and railway in East Africa.

_____

27. State the importance of Lake Katwe to the people who live around it.

_____

28.

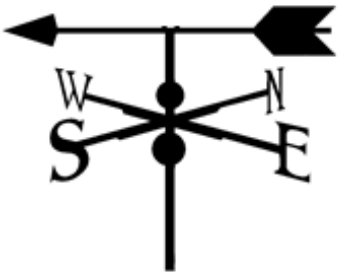

Use letter **M** to show the direction where the wind is blowing from the diagram below.

29. Mention any one African country found in the Atlantic Ocean.

_____

30. State one reason why Kapchorwa is cooler than Kampala.

_____

31. How are holidays important to school going children?

_____

32. Name one place in Uganda where limestone is mined.

_____

33. Write down any one duty of a government to the citizens.

_____

34. Give a reason why the Ice-ward side of a mountain is not suitable for crop growing.

_____

35. Name the type of climate that covers the largest part of Africa.

_____

For questions 36 – 40, answer Either Christianity or Islam in a number but not both. No marks will be awarded to a candidate who attempts both alternatives in a number.

36. **Either:** Give any one way God rewards a child who respects his/her parents.

_____

OR: Give any one way Allah rewards a Muslim child who respects his/her parents.

_____

37. **Either:** Name the servant of God who was thrown in the lion's den

_____

OR: Name the first Caliph of Prophet Muhammad

_____

38. **Either:** Give a reason why Christians sing songs of praise to God.

_____

OR: Give a reason why Muslims worship Allah in their daily life.

_____

39. **Either:** Name the first of the Ten Commandments God gave to Moses.

_____

OR: Name the main pillar of Islam.

_____

40. **Either:** How do Christians benefit from paying tithe in the church?

_____

Or: Give any one way Muslims benefit from giving Zakat.

_____

SECTION B

Questions 41 to 55 carry four marks each

41 a) What do we call the increase in the number of people living in an area at a given time?

_____

b) State any two reasons why towns have more people than villages.

i) _____

_____

ii) _____

_____

c) What can the government of Uganda do to encourage people to stay in villages?

_____

42 a) Name the continent where the Christians missionaries originated from to come to East Africa.

_____

b) Mention any two changes missionaries brought in East Africa.

i) _____

ii) _____

c) State one problem missionaries faced while doing their work in Uganda.

_____

43.

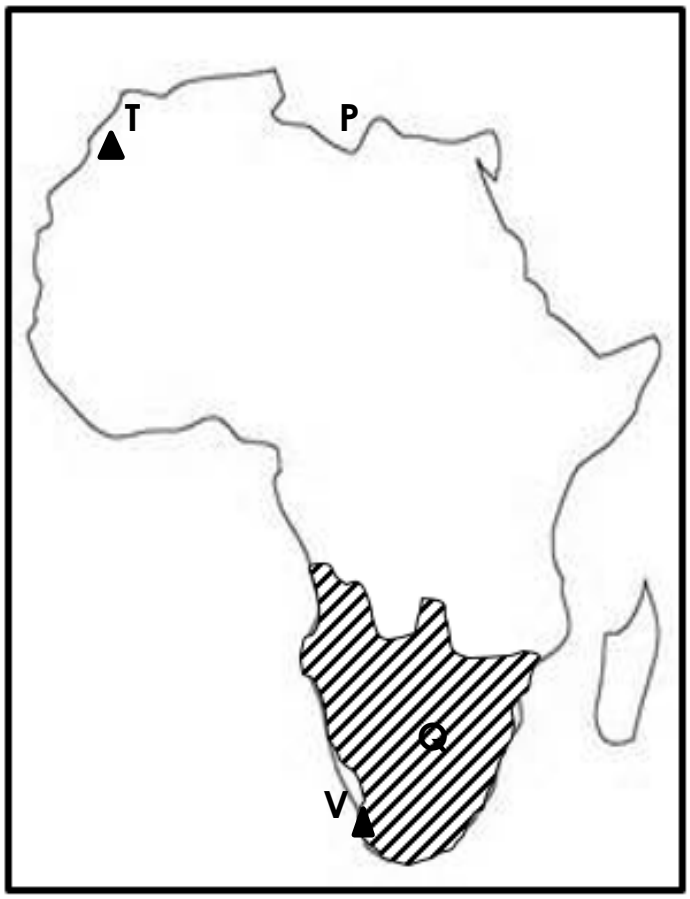

Study the sketch map of Africa below and answer the questions that follow.

a) Draw the major line of longitudes on the map below.

b) Name the water body marked **P**.

_____

c) What name do we give to the region in the shaded area marked **Q**?

_____

d) How was the formation of mountain marked **T** similar to mountain marked **V** on the map?

_____

44 a) Name the two taxes that were introduced in Uganda by the signing of the Buganda agreement of 1900.

i) _____

ii) _____

b) Give one reason why many Ugandans were against paying taxes during the colonial period.

_____

c) What was the main reason for the signing of the 1900 Buganda agreement?

_____

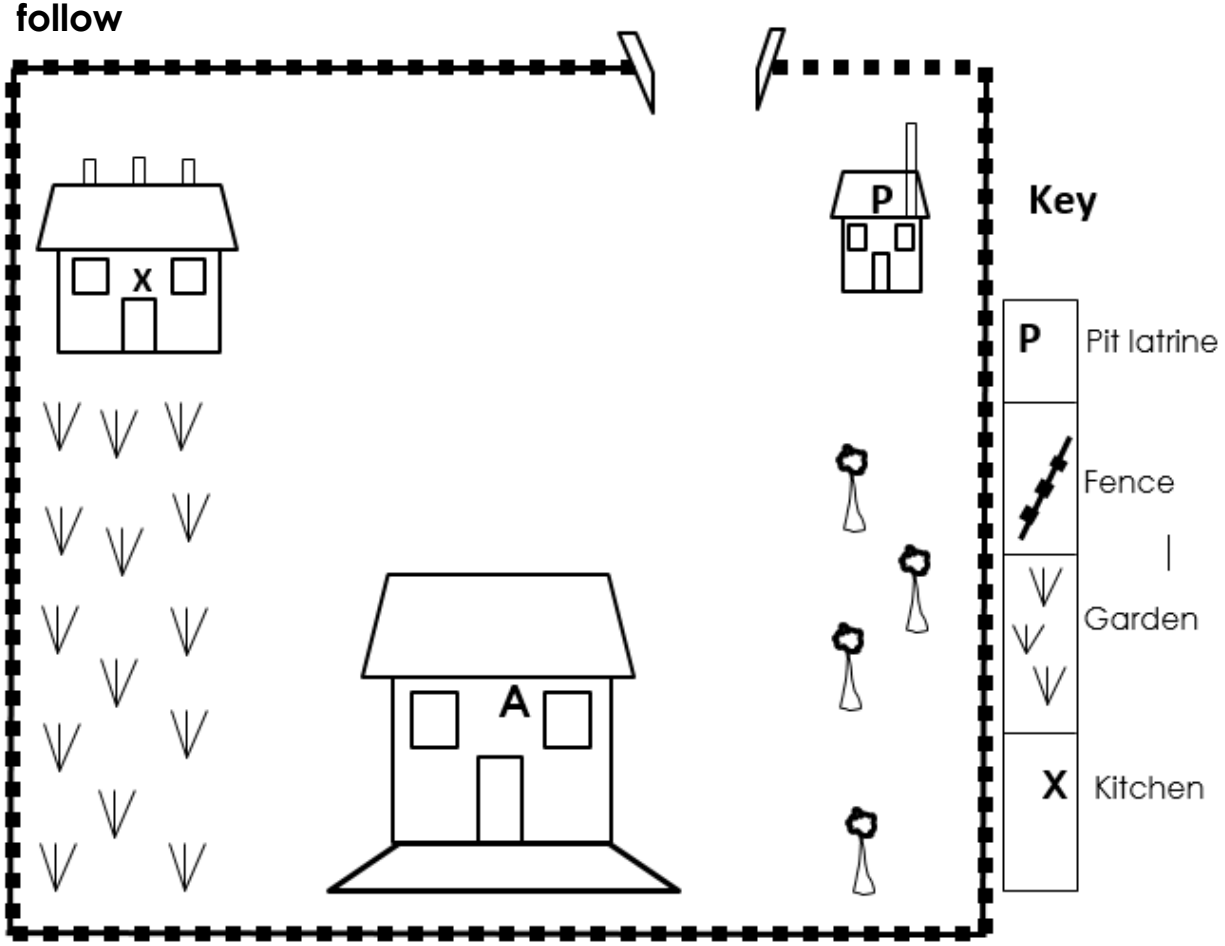

45 **Below is a sketch map of a home. Use it to answer question that follow**

a) How useful is feature marked A in a home?

_____

b) Give one way feature labelled ▬▬▬ helps to promote security in a home.

_____

c) What is the use of the trees in the above home?

_____

d) Mention one way feature marked promote food security in that home.

_____

46 a) Name the common market that unites the countries found in the geographical region of East Africa.

_____

b) State any one reason why the East African Community was formed.

_____

c) Which organ of the East African (EAC) settles misunderstanding among member states?

_____

d) Give any one way the collapse of the East African Community affected member countries in 1977.

_____

47 a) Write down any one basic need people get from markets.

_____

b) How are markets important to the people in the neighbourhood?

_____

c) Mention any two ways people can meet their needs in the daily life.

i) _____

ii) _____

48 a) Name the body that organizes national elections in Uganda.

_____

b) Mention any two activities the above mentioned body does during national elections.

i) _____

ii) _____

c) State any one challenge faced by the above body in Uganda.

_____

49 a) Mention any two means of road transport.

_____

b) Identify any one measure of transport.

_____

c) State any one benefit of good road network to a country like Uganda.

_____

50 a) Give any one organ of a democratic government.

_____

b) State any two ways the government of Uganda can pass information to her citizens.

i) _____

ii) _____

c) Mention any one problem faced by the government while providing social service to her citizens.

_____

For each of the questions 51 – 55, answer Either Christianity Or Islam in a number but not both in the same number. No mark will be awarded to a candidate who attempts both alternatives in a particular number.

51. **Either:** a) What was the symbol of God's covenant with Noah?

_____

b) Name any one of the sons of Noah.

_____

c) Why did God save Noah and his family from the floods?

_____

d) As a Christian child, what lesson do you learn from the life of Noah?

_____

Or: a) Why is Prophet Nuhu remembered in Islam?

_____

b) Name any one son of Prophet Nuhu.

_____

c) Why did Allah save Prophet Nuhu and his family from the floods?

_____

d) As a muslim child, what lesson do you learn from the life of Prophet Nuhu?

_____

52 **Either:**

Therefore the Lord Himself will give you a sign; Behold, the virgin shall conceive and bear a son and shall call His name Immanuel.

(Isaiah 7:14)

a) Who is referred to as the son in the above verse?

_____

b) Who was the mother of the above son?

_____

c) Give one way the birth of the son named in a) above was a blessing to mankind.

_____

d) Name any one prophet in the New Testament who prophesied the birth of God's son.

_____

Or: a) Who was the mother of Prophet Muhammad.

_____

b) Where was Prophet Muhammad born?

_____

c) Give two ways the birth of Prophet Muhammad was a blessing to the Islamic religion.

i) _____

ii) _____

53 **Either:** a) What kind of advice did Prophet John the Baptist give to people before the coming of Jesus Christ.

_____

b) State any two examples of good advice you can give to a friend.

i) _____

ii) _____

c) Mention any one benefit of friendship.

_____

Or: What kind of advice did the Calphs give to the people in Medina after the death of Prophet Mohammed.

_____

b) State any two examples of good advice you can give to a friend.

i) _____

ii) _____

c) Mention any one benefit of friendship.

_____

54 **Either:** a) Which Christians event marks the end of the lent period?

_____

b) Apart from fasting, mention any two ways Christians communicate to God.

i) _____

ii) _____

c) How does a Christian benefit from fasting?

_____

Or: a) Which Islamic event marks the end of Ramadhan?

_____

b) Apart from fasting, mention any two ways Muslims communicate to Allah.

i) _____

ii) _____

c) How do Muslims benefit from honouring Ramadhan?

_____

55 Either:

Match the place in List A with the event in List B correctly

List A	**List B**
Golgotha	is where Jesus prayed on the night of His betrayal and arrest
Gethsemane	It was the promised land of the Jews
Canaan	It is where Jesus performed the first miracle
Cana	It is the place where Moses received the Ten Commandments from God
Mt Sinai	

Or:

Match List A with List B correctly

List A	**List B**
Ramadhan	It involves giving alms
Salat	It is a holy journey to Mecca
Zakat	Is fasting month in Islam
Shahadah	It means prayer in Islam
Hijja	

END