KISHE

KAMPALA INTEGRATED PRIMARY SCHOOLS SELF HELP EXAMINATIONS BOARD

PRIMARY SEVEN END OF TERM ONE 2024
SOCIAL STUDIES
DURATION: 2 HOURS 15 MINUTES

INDEX NUMBER	EMIS NUMBER						PERSONAL NUMBER		

Name:……

School:……

DO NOT OPEN THIS BOOKLET UNTIL YOU ARE TOLD TO DO SO.
Read the following instructions carefully.

1. This paper is made up of two sections: **A** and **B**
2. Answers to both sections must be written in the spaces provided in full sentences.
3. Section **A** has **50** questions (40 marks)
4. Section **B** has **5** questions (60 marks)
5. **Attempt ALL questions**. All answers to both Sections A and B **MUST** be written in the spaces provided
6. ALL answers must be written in blue or Black ball point or ink. Only diagrams And graphs work must be done in pencil
7. Unnecessary alternations of work will lead to loss of marks.
8. Any handwriting that cannot be easily Read may lead to loss of marks.

FOR EXAMINERS USE ONLY

QN.NO.	MARK	SIGN
1 - 10		
11- 20		
21- 30		
31- 40		
41- 43		
44- 49		
50- 52		
53- 55		
TOTAL		

SECTION A

1. Name the element of a good that helps a map reader to interpret symbols.

_____

2. Give one reason why the government conserves animals in national parks.

_____

3. Name any one mountain in Africa which was formed as a result of folding.

_____

4. State any one way in which a school benefits the neighbouring community.

_____

5. Mention any one landlocked member state of the East African community.

_____

6. State any one way the effects of poor waste management can be reduced in the community.

_____

7. How are the Karamojongs of Uganda similar to the Fulani of Nigeria in terms of occupation?

_____

8.

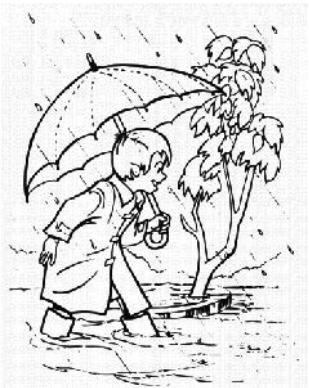

Name the condition of weather shown in the diagram below.

_____

9. State any one way how water falls contribute to the economic development of a country.

_____

10. If town X has an area of 200 square kilometres with a population of 480,00 people. What is the population density of town X?

11. Mention any one local craft raw material that is got from the environment.

_____

12. Give one reason why most mountain slopes in east Africa attract a large population.

_____

13. State any one way in which the government can reduce poverty in our community.

_____

14. Name the physical features that attract most European explores to west Africa.

_____

15. Give any one reason why some of Uganda's natural resources are not yet exploited.

_____

16. Why is it important for the government to organize regular free and fair election?

_____

17. Name the official who signed the 1900 Buganda agreement on behalf of the British protectorate government.

_____

18. State any one reason why the colonial rulers encouraged cultivation of cash crops in East Africa.

_____

19. Give any one benefit of transporting goods by road than using air transport.

_____

20. Why is Dr. Louis leaky historically remembered in Africa?

_____

21. Name the feature on the Uganda coat of Arms that symbolizes Uganda abundant wildlife.

_____

22. How is the work of the parliament similar to that of the district legislative assembly council (LEGCO)?

_____

23. What is a strait?

_____

24. Why do most trees in Sahara desert have very thin leaves?

_____

25. Mention the instrument used to measure air pressure at a weather station.

_____

26. Why is the equator the most important line of latitude?

_____

27. Apart from trading, give any one other reason for the coming of the Arabs to East Africa.

_____

28. Give one way the East African Community has promoted trade in East Africa.

_____

29. State any one way how Sir. William Mackinnon promoted development in Africa.

_____

30. Name any one tribe in East Africa that belongs to the river lake Nilotes.

_____

31. State any one way the police promote the welfare of people in the community.

_____

32. Give any one reason for the formation of political parties in Uganda before 1962.

_____

33. State any one way how leaders are important in the community.

_____

34. Mention any factor that makes it difficult for some people to access better health services.

_____

35. Joyce was going to the well in the evening and she saw her shadow on her right hand side. In which direction was the well?

_____

For questions 36 to 40 answer either Christianity or Islam but not both alternatives in a question

36. Either: Name Jesus apostle who was chosen to replace Judas Iscariot.

_____

OR: Name the first caliph according to Islam.

_____

37. Either: Why is death of man blamed on Adam and Eva?

_____

OR: Why is suffering and death blamed on Adam and Hawa?

_____

38. Either: What name is given to the final place of rest for the believers in God?

_____

OR: What name is given to the final place of rest for the believers in Allah?

_____

39. Either: Give the meaning of the term incarnation.

_____

OR: Give the meaning of the term Jihad.

_____

40. Either: How is Cana different from Canaan?

_____

OR State any one way how Umra is different from Hajj.

_____

SECTION B (60 MARKS)

41.

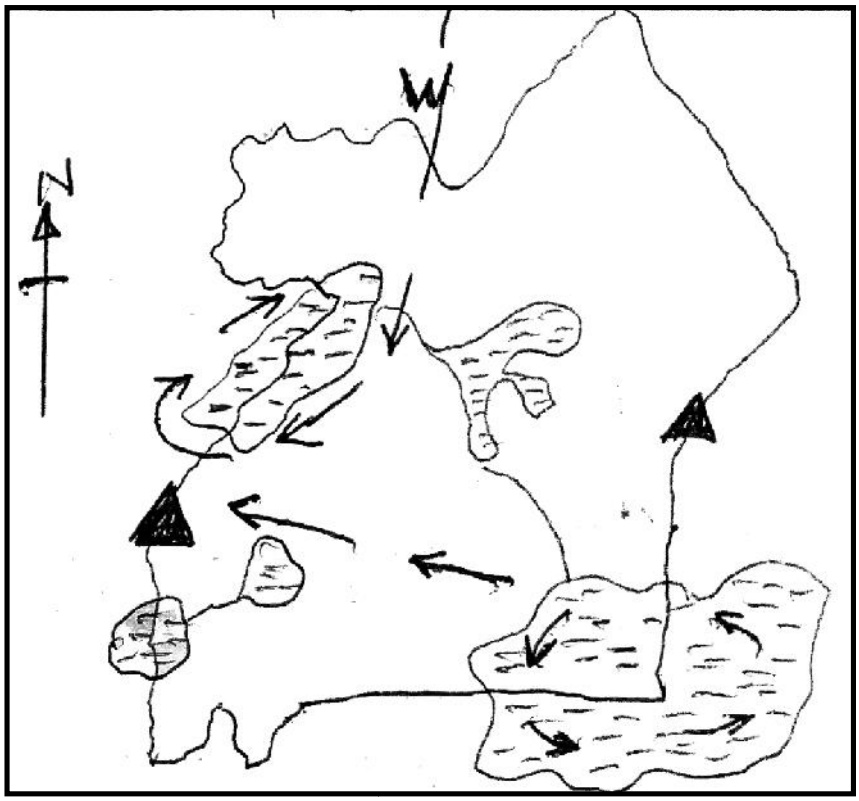

Study the map below and use it to answer questions that follow

a) Name the European explore who made the journey marked K.

_____

b) Why did the explorer in (a) above circumnavigate Lake Victoria?

_____

c) Mention any one discovery made by the explorer who made the journey marked W.

_____

d) Why did most explorers who came to Uganda passed through Tanzania?

_____

42a) Name any one ethnic group that entered into Uganda through the

northeast.

_____

b) State any one problem that was faced by ethnic groups during their course of movement.

_____

c) Give any two causes for the migration of different ethnic groups in East Africa.

i)_____

ii)_____

43a) Name any one mineral mined from Lake Magadi in Kenya.

_____

b) State any two ways mining industry has promoted economic development in East Africa.

_____

c) Give any one step the government should take to improve the mining industry in Uganda.

_____

44a) How was prince Henry the navigator helpful to the European colonialists who came to Africa?

_____

b) Why was Africa referred to as a dark continent by the early Europeans?

_____

c) Give any two factors that made Africa's interior unknown to the early Europeans.

i)_____

ii)_____

45a) Give any two reasons why the member states revived the East African Community.

i)_____

ii)_____

b) Mention any one organ of the East African Community.

_____

c) Write down the East Africa Community motto.

_____

46.

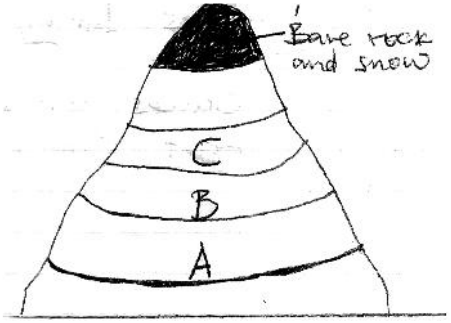

Study the diagram below showing vegetation distribution on a mountain and use it to answer questions that follow.

a) Name the vegetation zone marked A.

_____

b) Why are mountain gorillas very common in zone marked B?

_____

c) State any factor that favours lumbering in the zone marked B.

_____

d) Mention any one tree species that commonly grows in the zone marked B.

_____

47a) Give the meaning of the term population distribution.

_____

b) State any one cause of a high population growth rate in an area.

_____

c) Give any two economic benefits Uganda enjoys due to her high population density.

i)_____

ii)_____

48) Mention any two major tourist attractions in Uganda.

i)_____

ii)_____

b) Give one way the tourism industry is important to the country.

_____

c) State any one way the tourism industry can be improved in Uganda.

_____

49a) Give the meaning of the term slave trade.

_____

b) Mention any two trade items that were brought to Africa during slave trade.

i)_____

ii)_____

c) How did salve trade affect the

_____

50.

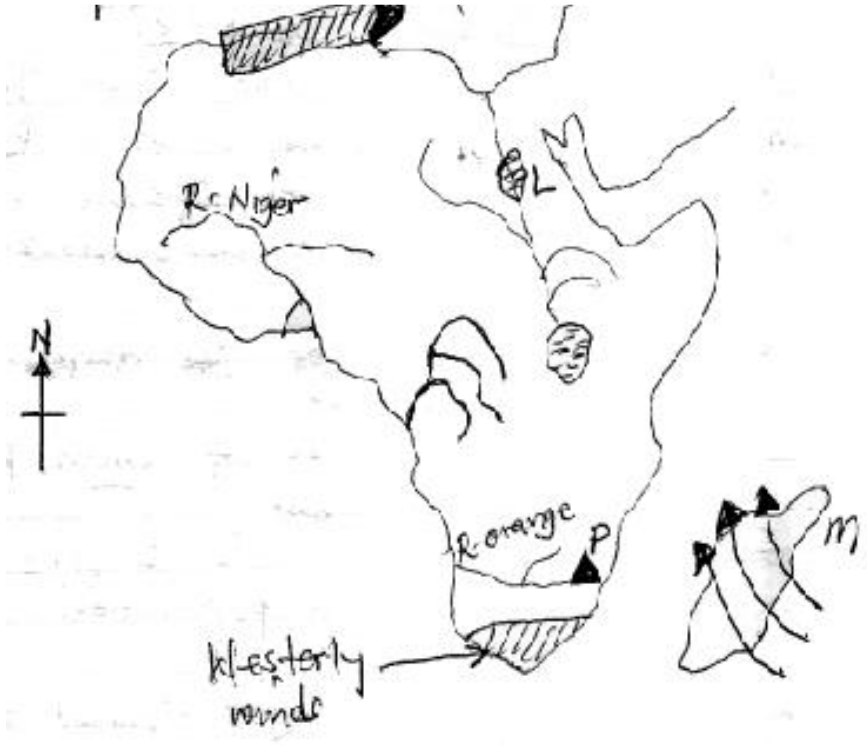

Study the map below and use it to answer the questions that follow.

a) Name the manmade lake marked L

_____

b) Which type of climate is experienced in the shaded regions on the map?

_____

c) How was mountain marked P formed?

_____

d) How do winds marked M affect the climate of Africa?

_____

For questions 51 to 55 answer either Christianity or Islam but not both alternatives in a question

51. Either: a) Give any two reasons why Jesus performed miracles

i)_____

ii)_____

b) Mention any two ways in which Jesus miracle brought happiness and Joy in the community

i)_____

ii)_____

OR: a) Mention any two miracles prophet Muhammad performed.

i)_____

ii)_____

b) Give any one reason why prophet Muhammad performed miracles

_____

c) What enables prophet Muhammad to perform miracles

_____

52. Either: a) Give the meaning of the term marriage.

_____

b) Give any two reasons why Christians marry.

i)_____

ii)_____

c) State any one way in which early marriage can be reduced in the society today.

_____

OR: a) Give the meaning of the Nikah

_____

b) State any two reasons why Muslims marry.

i)_____

ii)_____

c) Give any one way how early marriage can be reduced in the society

_____

53. Either: Match the information in List A with that given in List B correctly

A	B
Daniel	fed on locust and honey
Saul	went to heaven alive
John the Baptist	was thrown in the lion's den
Elijah	persecuted the early church

a) Daniel _____

b) Saul _____

c) John the Baptist _____

d) Elijah _____

54. Either: "You are to undergo circumcision and it will be the sign of the covenant between me and you.

a) Who said the above words?

_____

b) To whom were the above words given?

_____

c) Mention any two promises God made to the above person.

i)_____

ii)_____

OR: "Say to them, "Allah gives you life, then causes you to die, then he will assemble you on the day of resurrection about which there is no doubt. But most mankind not (Sura Al-Jathiyah45:36)

a) Who said the above words?

_____

b) To whom were the above words given?

_____

c) What role will Angel Israfeel play on the day of Judgement

_____

d) Mention any one sign of the day of judgment.

_____

FOR BOTH

55. a) Mention any two act that destroy peace in the community.

i)_____

ii)_____

b) State any one traditional way of reconciling with one another.

_____

c) Give one reason why it is always important for people to reconcile with one another.

_____

END