RAPHA EXAMINATIONS BOARD

Email: raphaexaminationsboard@gmail.com

Tel: +256 778710993

HOLIDAY PACKAGE

TERM TWO 2024

CLASS: MIDDLE

Pupil's Name: .....

.....

CLASS TEACHER'S NAME:

.....

SIGNATURE: .....

PARENT'S NAME: .....

CONTACT: .....

MIDDLE CLASS
LANGUAGE DEVELOPEMENT

I. Read and draw.

the sun _____ a tap _____

a bag _____ a rat _____

a car _____ a mat _____

2. Circle the correct word.

hne	hen	nhe
bed	bde	dbe
teer	rtee	tree
arm	mra	amr
tni	tin	nti

RAPHA EXAMINATIONS BOARD

3. Match correctly.

a 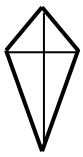

k 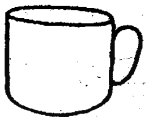

h 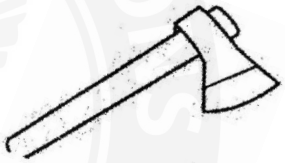

c 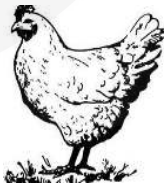

m 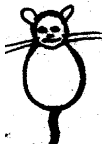

RAPHA EXAMINATIONS BOARD

4. Make words.

ma-n _____ cu-p _____

he-n _____ bo-x _____

ca-t _____ mu-g _____

5. Name the pictures.

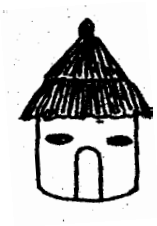
a _____

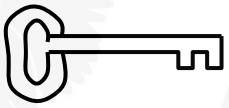
a _____

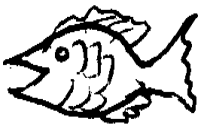
a _____

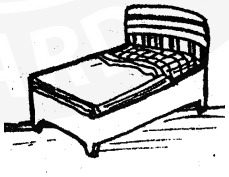
a _____

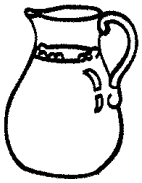
a _____

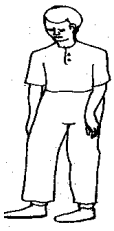
a _____

(fish, key, bed, man, jug, hut)

6. Match correctly.

pa	map
ra	sack
na	rack
sa	pan
ma	nap

RAPHA EXAMINATIONS BOARD

7. Read and draw.

a pen _____ an ant _____

a tree _____ a tap _____

8. Circle correctly.

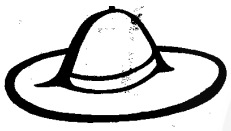

hat hut hen

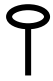

tin pin pen

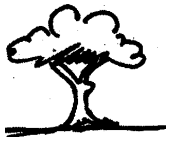

tap mat tree

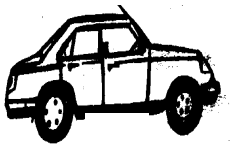

car cat cow

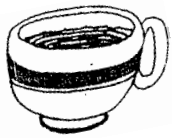

mug cup jug

9. Circle the correct sound.

s ſ ſ

ɔ c c

e ə ɒ

ɥ ɥ h

ɑ ɒ ɑ

RAPHA EXAMINATIONS BOARD

I0. Read and match correctly.

a book 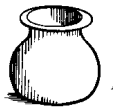

a mug 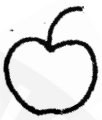

a fan 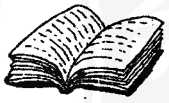

an apple 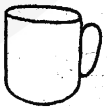

a pot 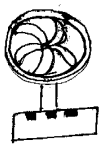

RAPHA EXAMINATIONS BOARD

ENVIRONMENT

I. Read and draw the pictures.

a mat _____ a mug _____

a pen _____ a bus _____

the sun _____

2. Name the pictures

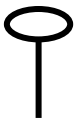 a _____ 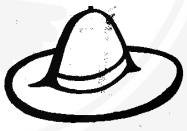 a _____

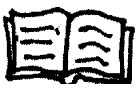 a _____ 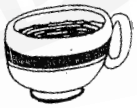 a _____

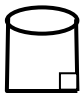 a _____ 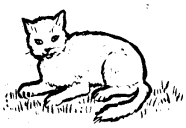 a _____

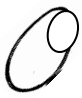 an _____

(pin, book, tin, hat, cat, egg)

3. Read and circle correctly.

mat 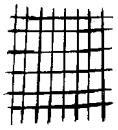 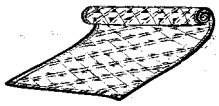

ball 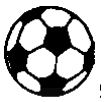 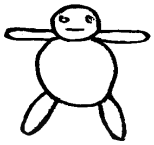

cup 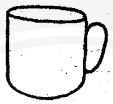 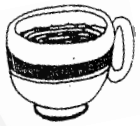

pin 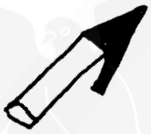 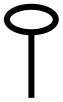

5. Read and match correctly.

an egg 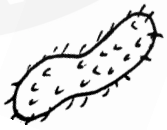

a fish 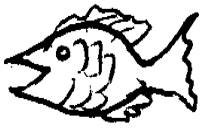

a yam 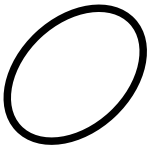

RAPHA EXAMINATIONS BOARD

6.

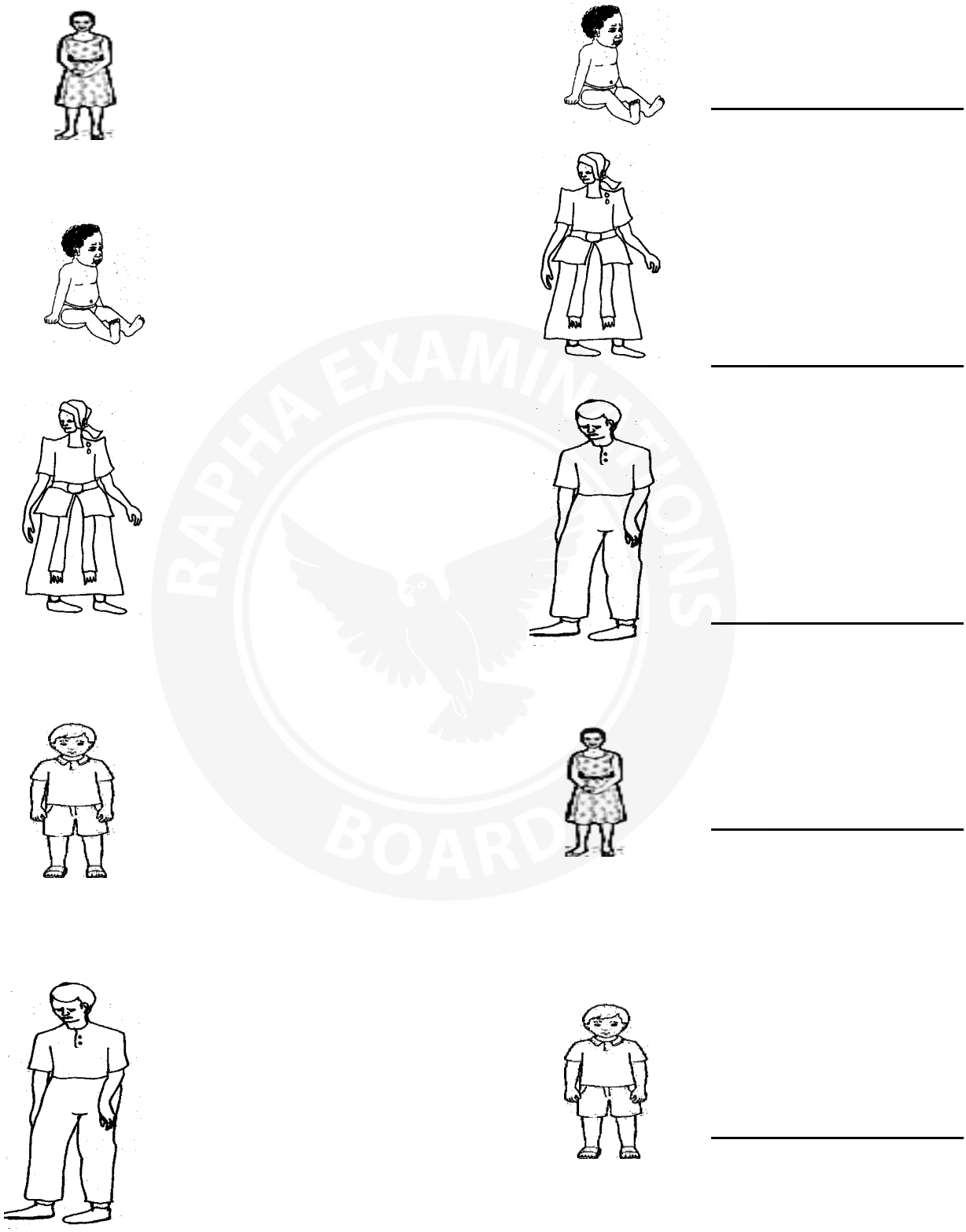

Match the same people and draw.

RAPHA EXAMINATIONS BOARD

7. Match the same and draw.

hut axe _____

net sun _____

hat hut _____

sun net _____

axe hat _____

RAPHA EXAMINATIONS BOARD

8. Read and draw the pictures.

a pot	a boy	a jug
a hen	a tin	a fish

9.

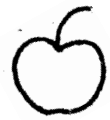

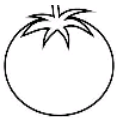

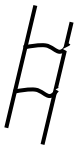

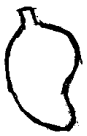

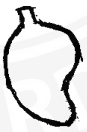

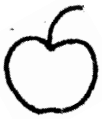

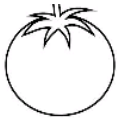

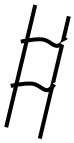

Match the same and draw.

I0. <u>Draw and shade a mango.</u>

RAPHA EXAMINATIONS BOARD

MATHEMATICS

I. Copy and learn.

0	I	2	3	4	5	6	7	8	9	I0

2. Count and circle the number.

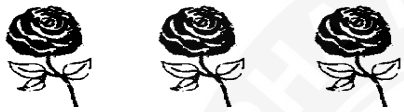

2 7 3

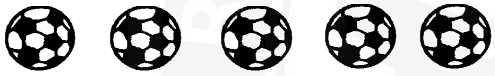

5 9 4

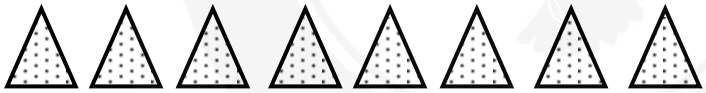

I 6 8

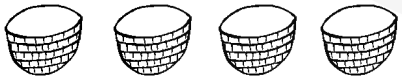

2 4 I0

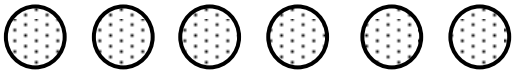

9 7 6

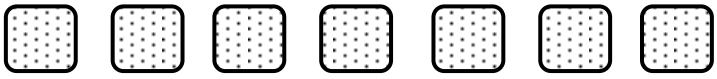

7 2 0

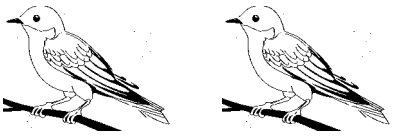

5 2

3

3. Draw the beads.

6 =

7=

2 =

3 =

5 =

4 =

4.

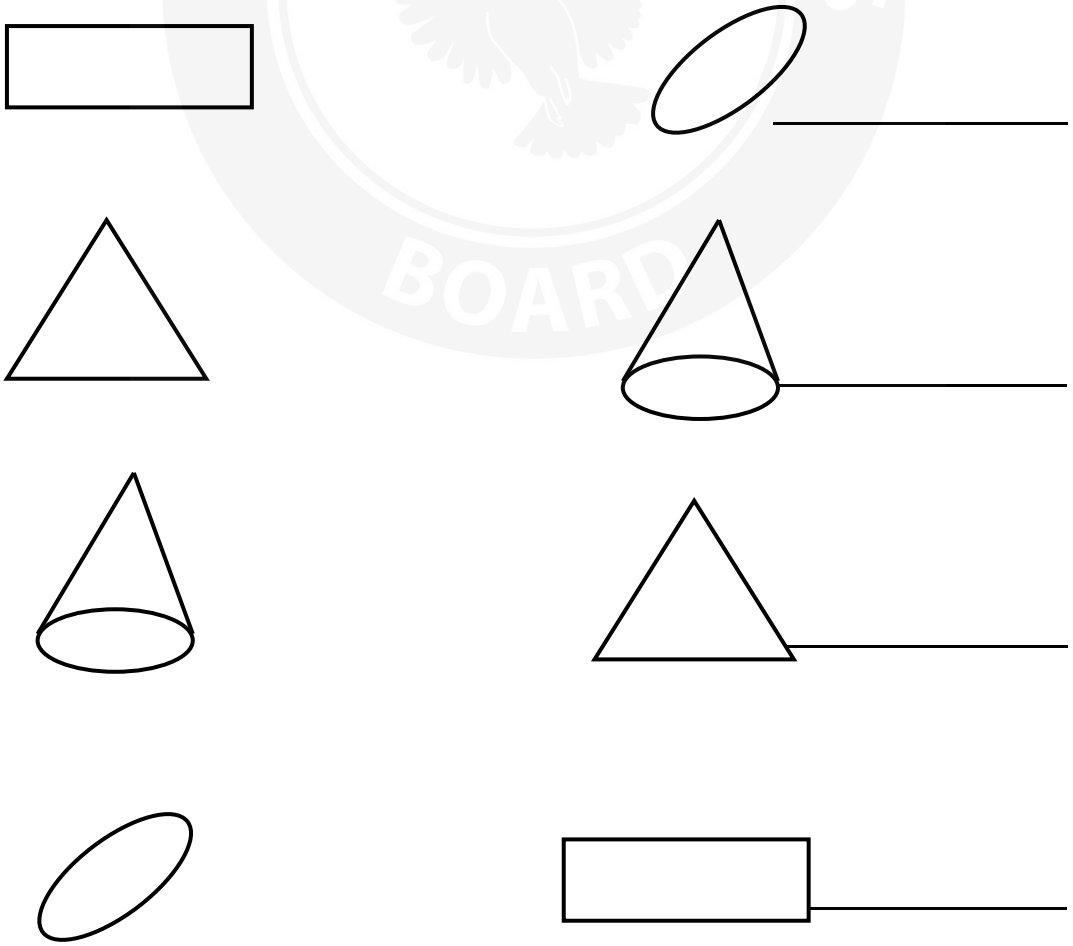

Match and draw the shapes.

5.

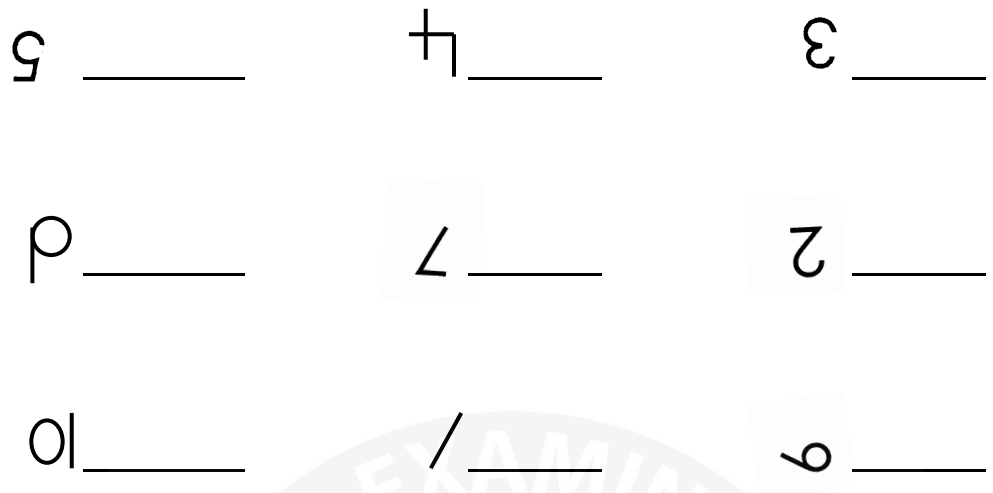

Write correctly.

6. Count and write the number.

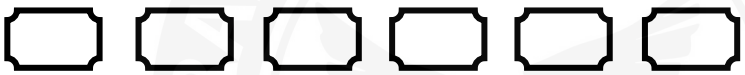 = _____

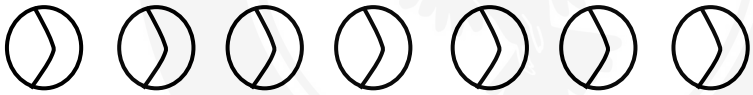 = _____

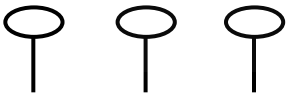 = _____

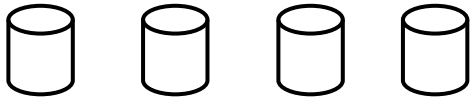 = _____

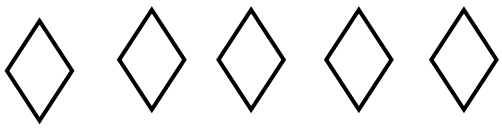 = _____

7. Name the shapes.

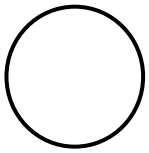 _____

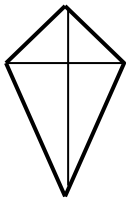 _____

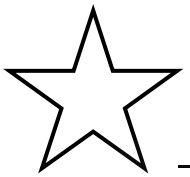 _____

(a kite, a circle, a star)

8.

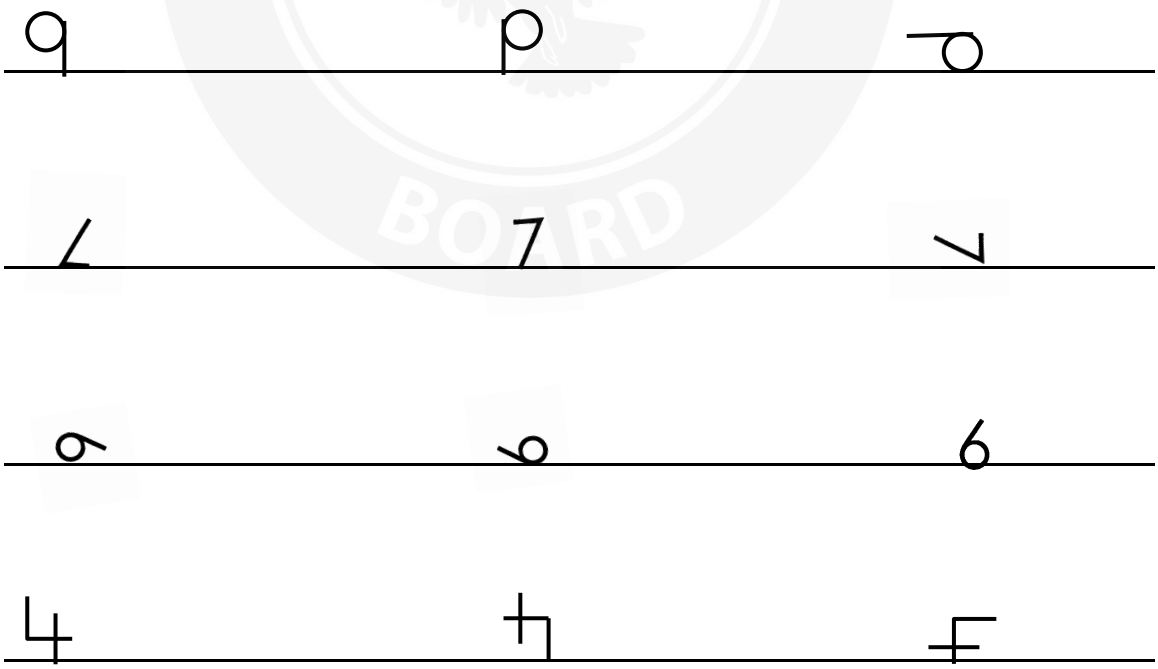

Circle the correct number.

9.

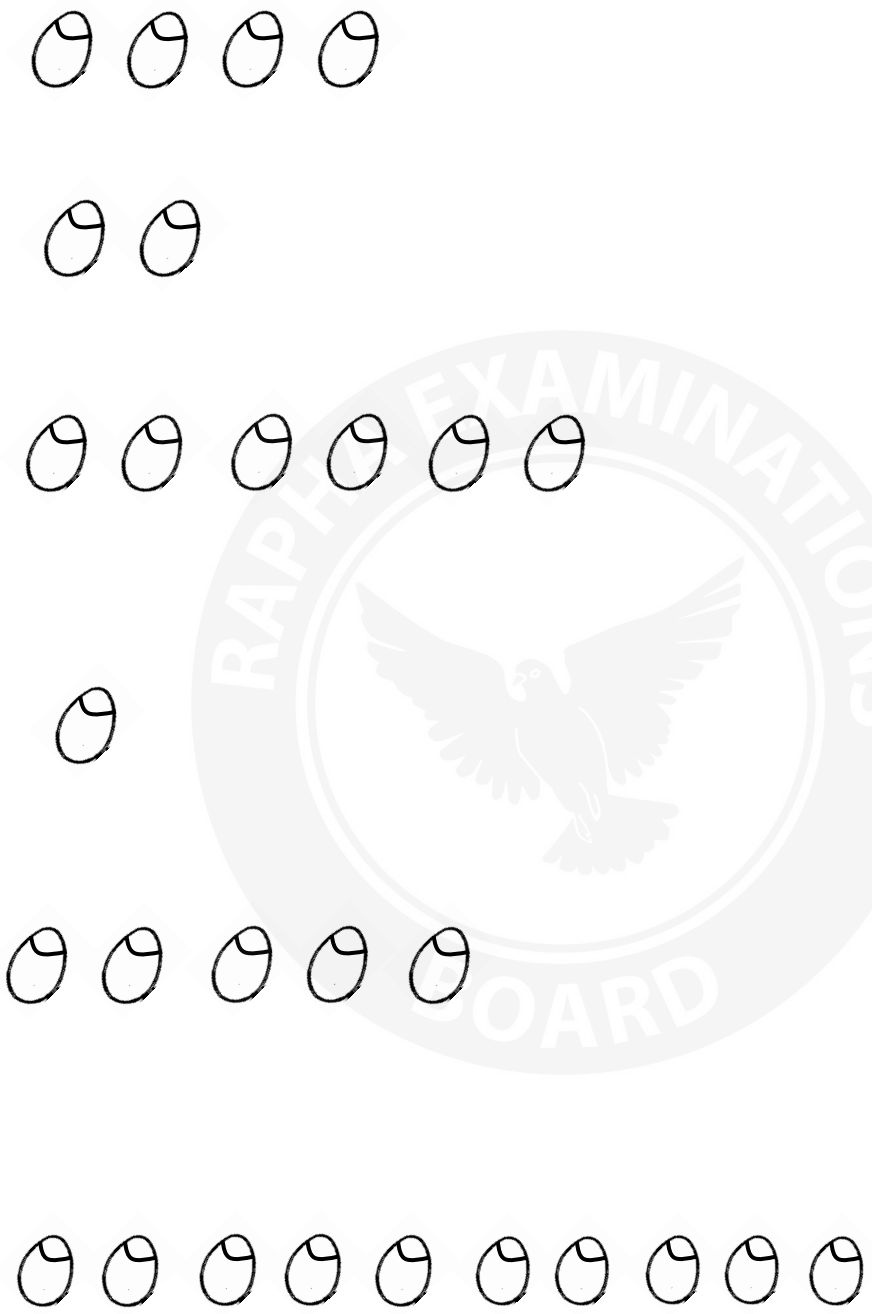

Count and match correctly.

10

5

1

2

4

6

I0. Count and write the number.

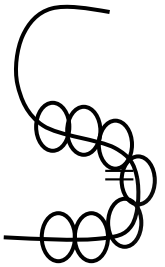 = _____

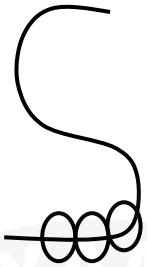 = _____

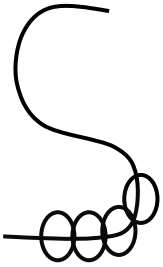 = _____

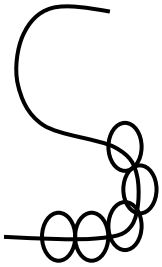 = _____

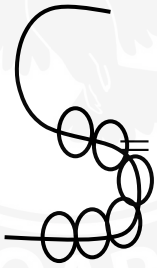 = _____

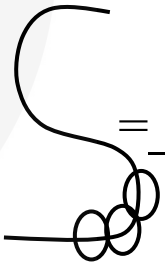 = _____

RAPHA EXAMINATIONS BOARD

Email: raphaexaminationsboard@gmail.com